Phases of the Moon

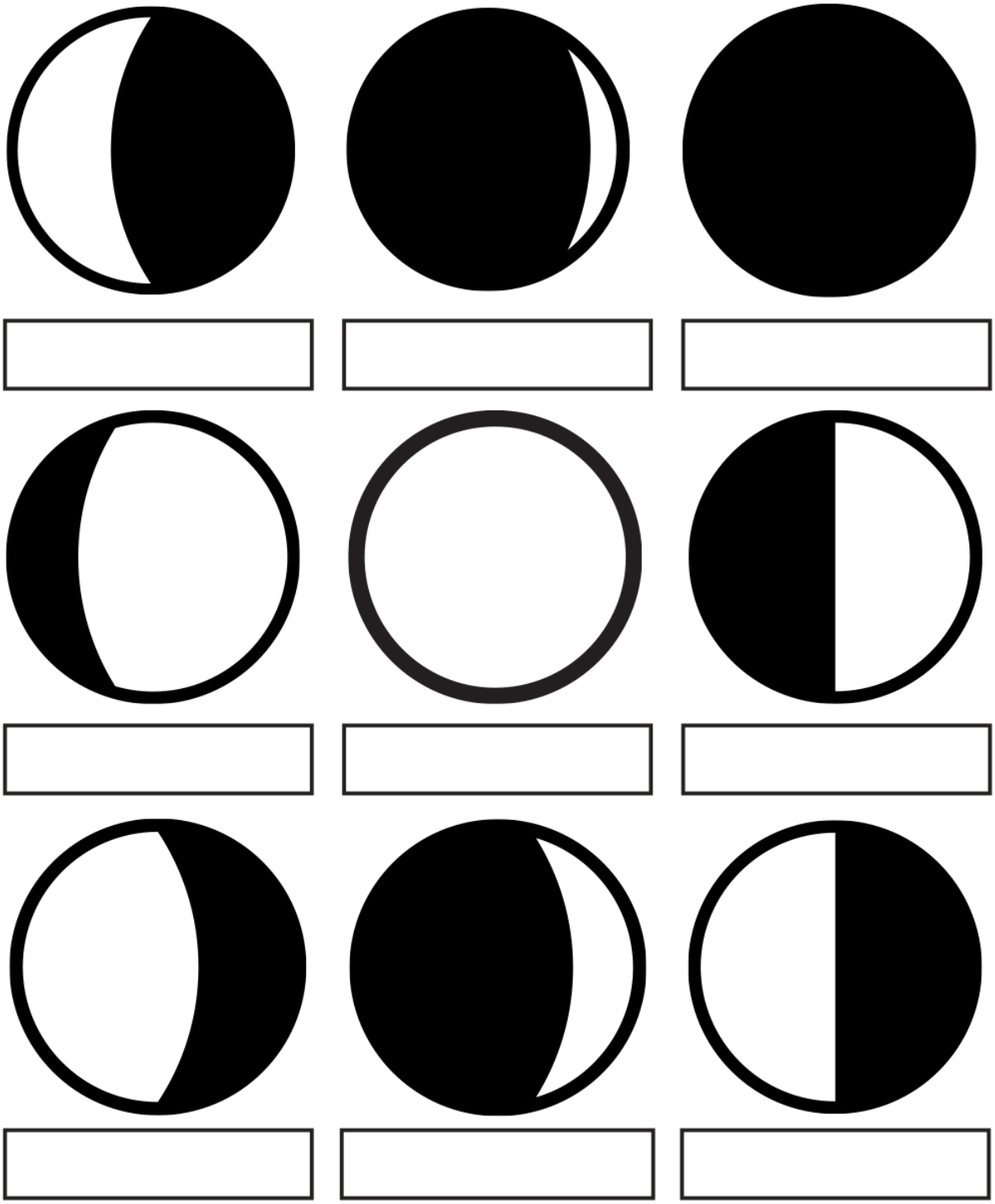

Name each phase of the moon

Answer Key

Phases of the Moon

Write which phase of the moon is shown.

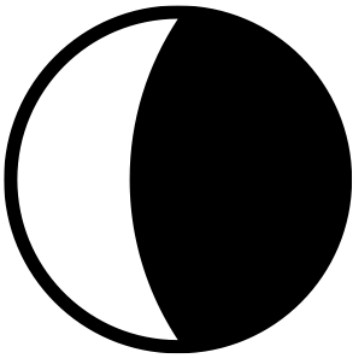

waning crescent

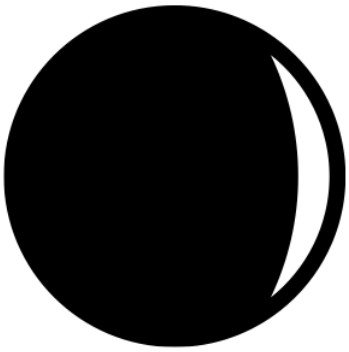

waxing crescent

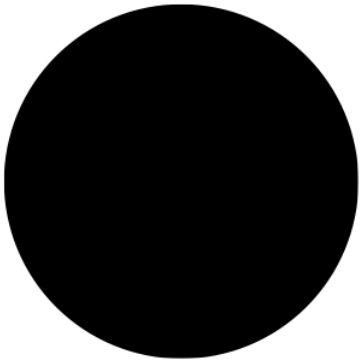

new moon

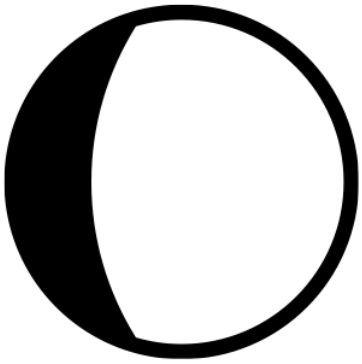

waxing gibbous

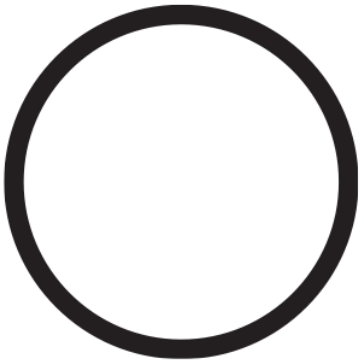

full moon

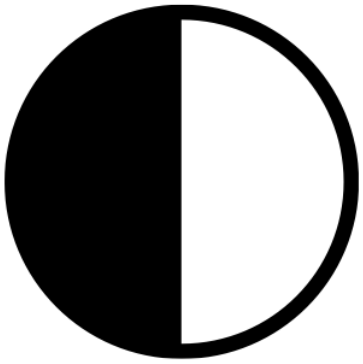

first quarter

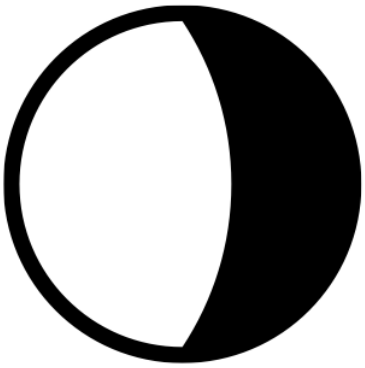

waning gibbous

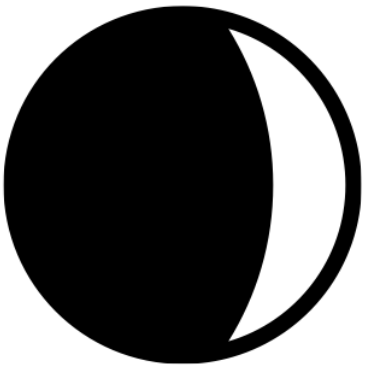

waxing crescent

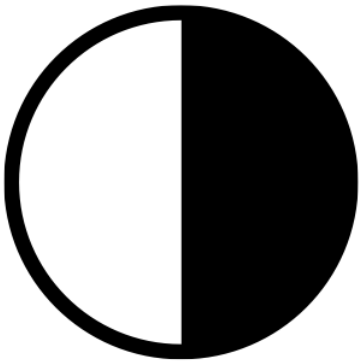

last quarter